Make a Clock!

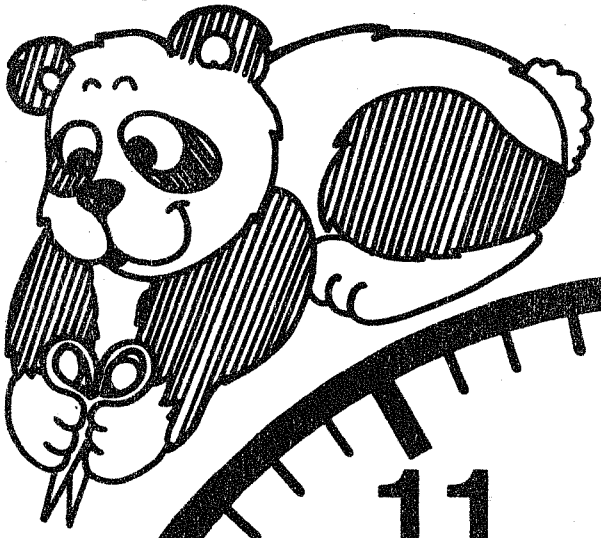

Carefully cut out the clock and hands.
Put them together using a brad fastener.
Write your name on the back of the clock.

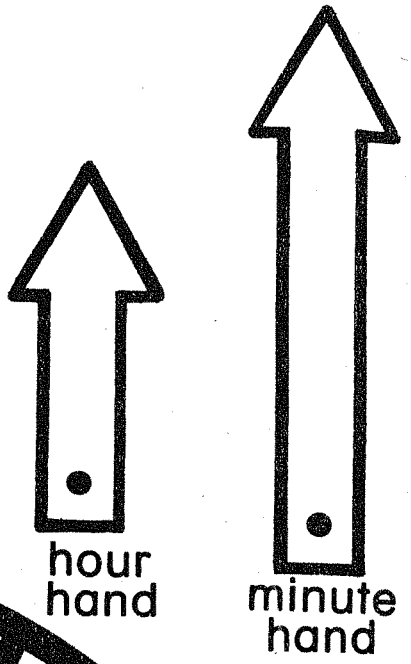

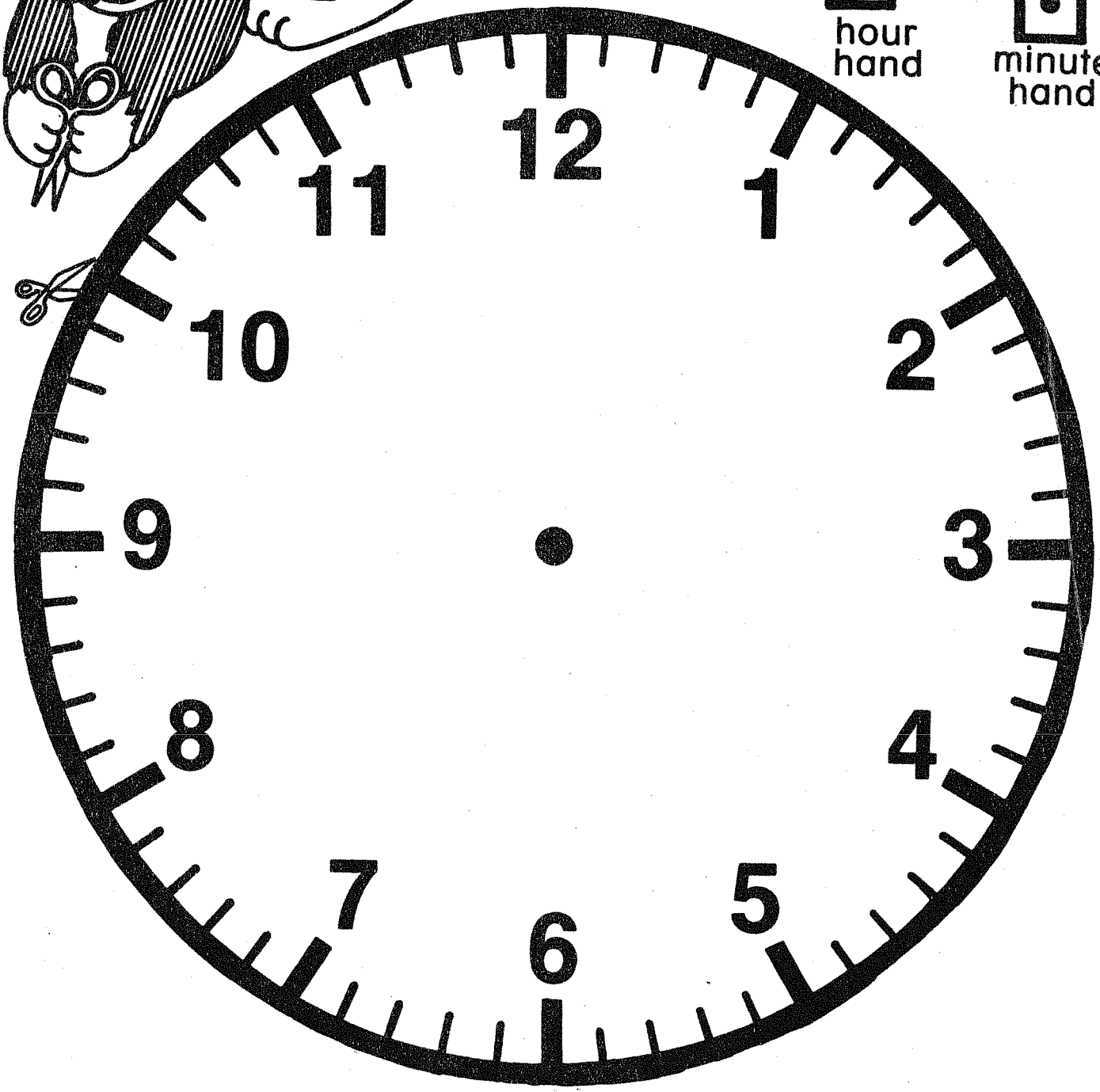

Peter Panda says,
"Take care of your
new clock."

Teacher: See p. 239 for ideas on how to use this page.

© Frank Schaffer Publications, Inc.

Name_____ Date_____

O'Clock: Write the Time

Directions: Write the digital time under each clock.

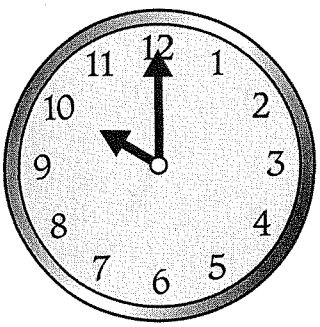

10 : 00

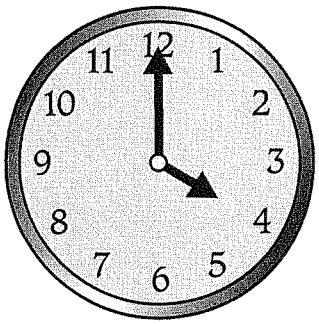

_____ : _____

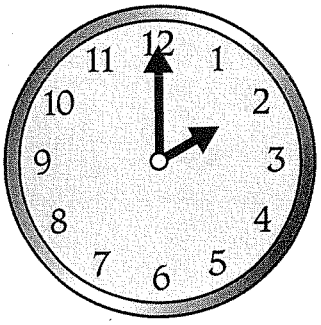

_____ : _____

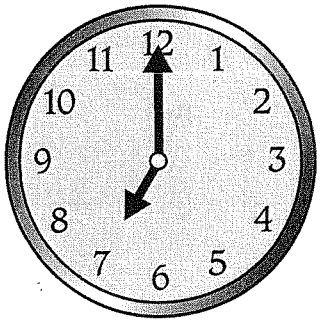

_____ : _____

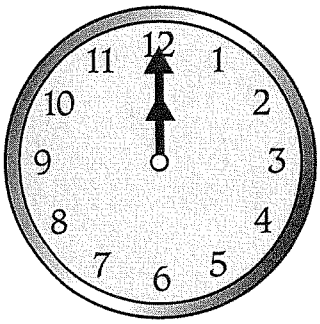

_____ : _____

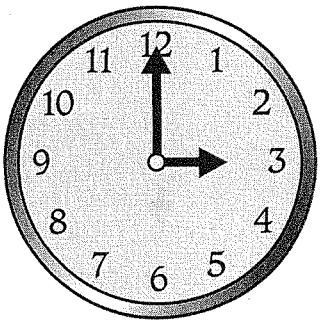

_____ : _____

Copyright © 2003 Linworth Publishing, Inc.

Name_____ Date_____

O'Clock: Write the Time

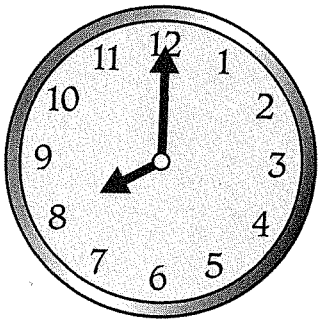

Directions: Write the digital time under each clock.

8:00

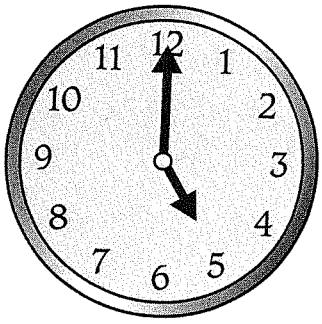

_____ : _____

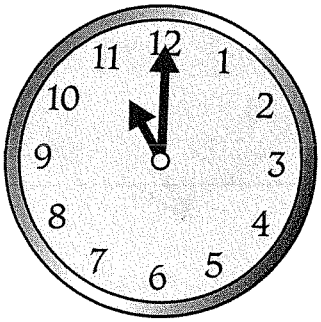

_____ : _____

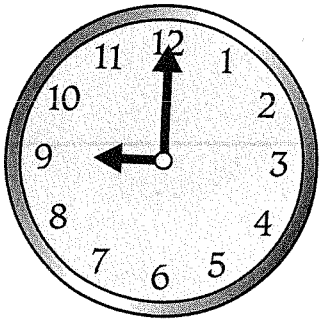

_____ : _____

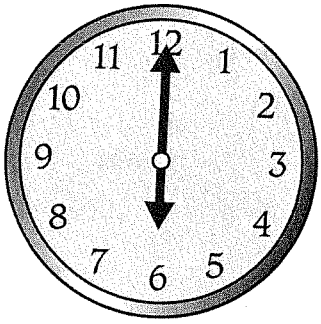

_____ : _____

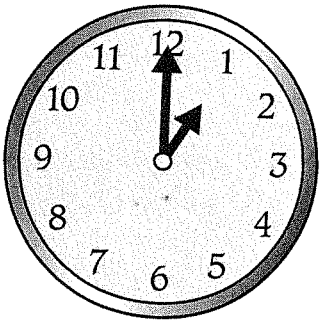

_____ : _____

Copyright © 2003 Linworth Publishing, Inc.

Name_____ Date_____

O'Clock: Draw the Hands

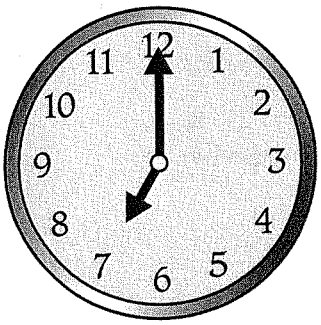

Directions: Draw the hands on each clock to show the time.

7:00

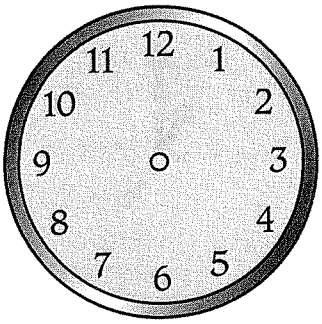

3:00

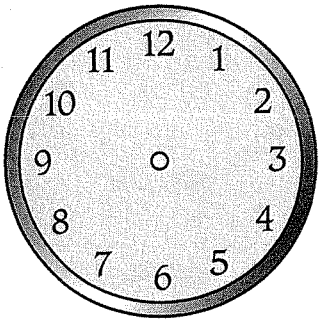

12:00

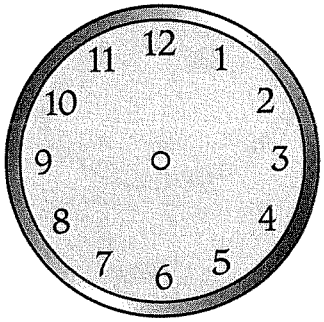

1:00

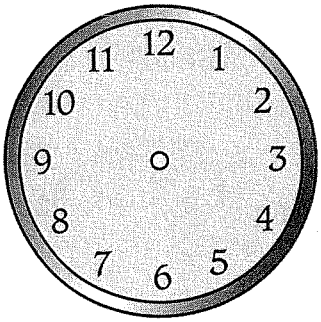

9:00

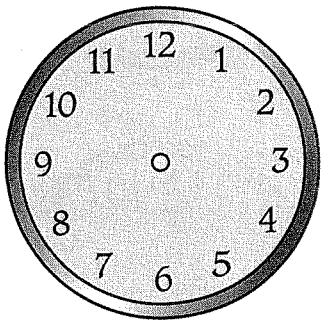

5:00

Copyright © 2003 Linworth Publishing, Inc.

Name _____ Telling time
Hour

Sleepy Time

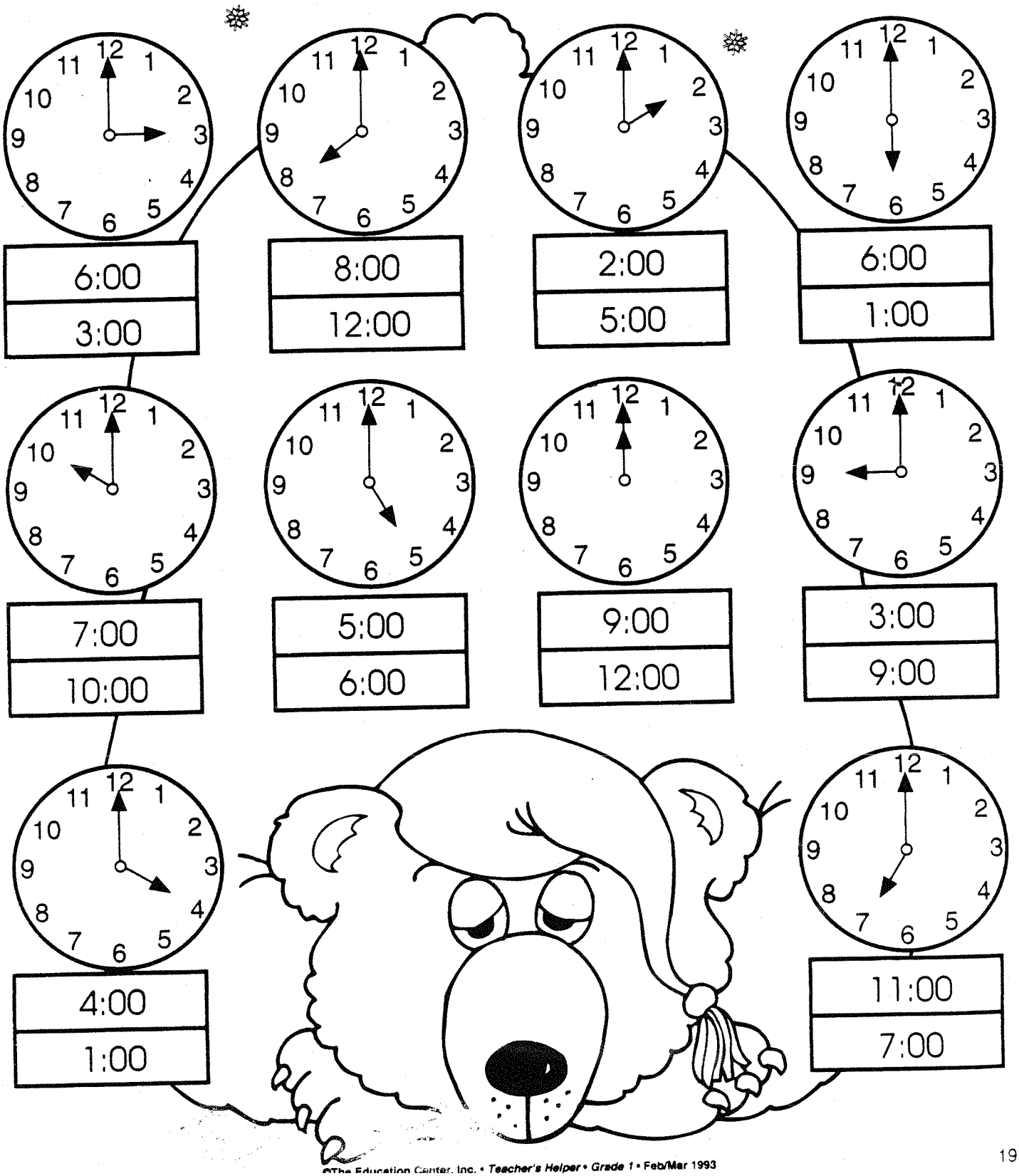

Color the box that shows the time.

Name _____

Reteach 78

Relating Time to Events

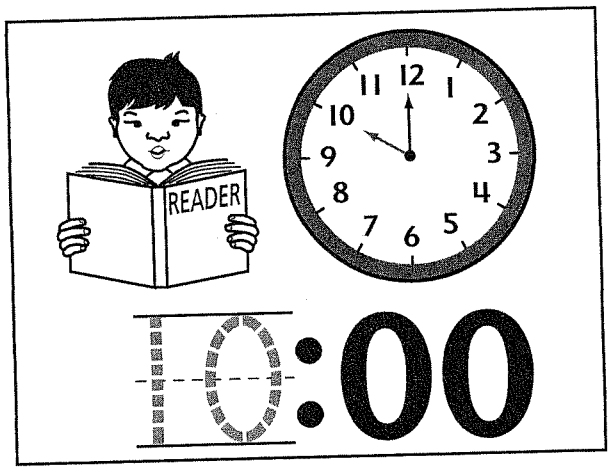

What time is it? What is the boy doing?

Write the time.

1

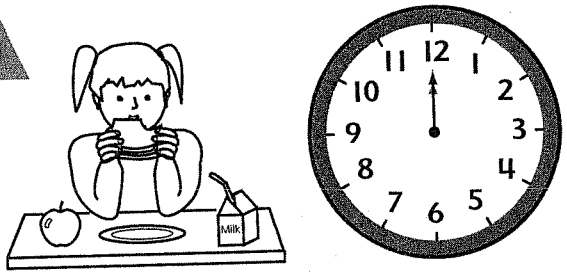

_____ :00

2

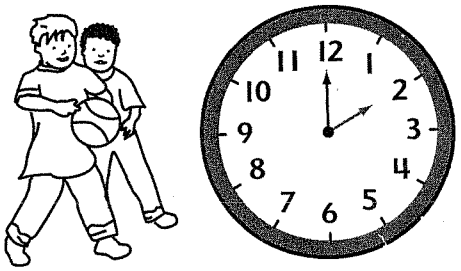

_____ :00

3

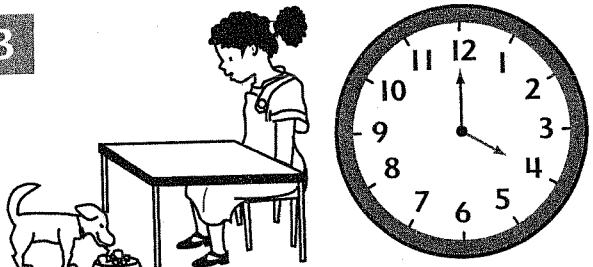

_____ :00

4

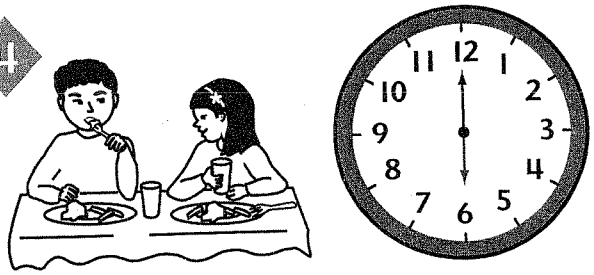

_____ :00

Extra Support Post a simple daily schedule and refer to it during the day. Change the schedule as needed and explain why this can be done. Discuss which events have times that you cannot change.

Teacher Note: Use after Quick Check page 220 to reteach Unit 7, Lesson 6. **(K)**

Name_____ Date_____

O'Clock: Draw the Hands

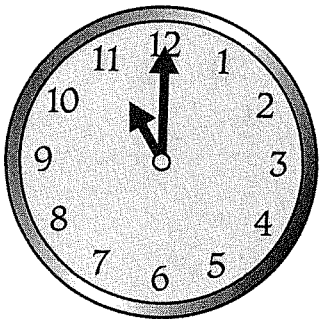

Directions: Draw the hands on each clock to show the time.

11:00

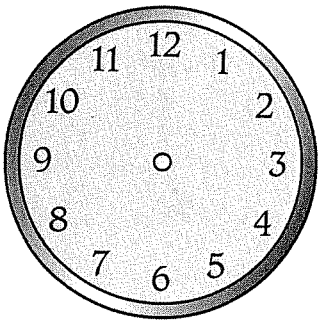

8:00

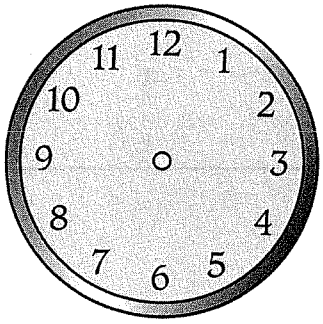

2:00

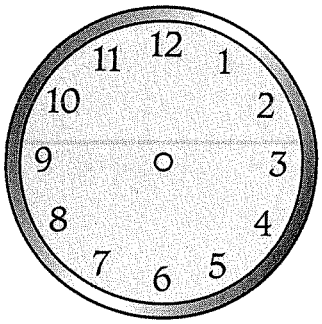

6:00

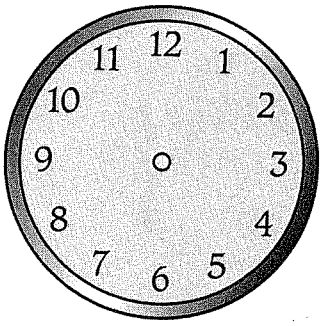

4:00

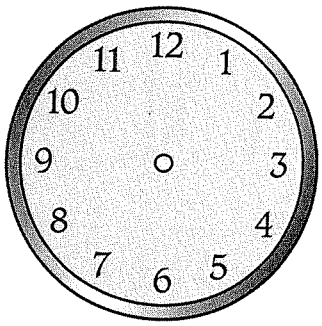

10:00

Copyright © 2003 Linworth Publishing, Inc.

Name _____ Skill: Half hour

Half Past

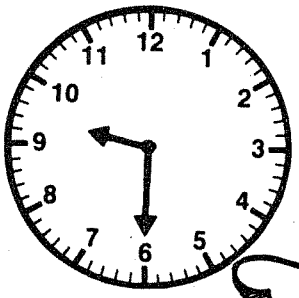

9:30

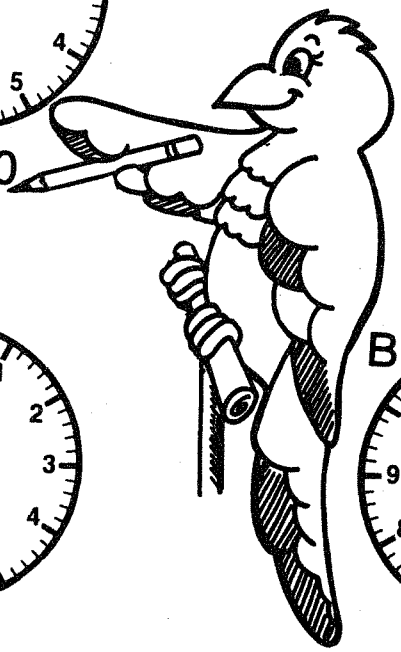

The hour hand is half past the 9.
The minute hand is on the 6.
It is 9:30.
It is **half past 9.**

Draw the missing hand on each clock.

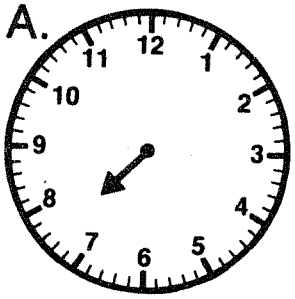

A.

7:30

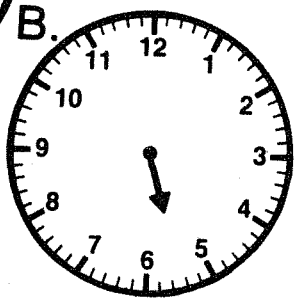

B.

5:30

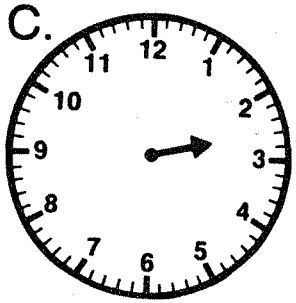

C.

2:30

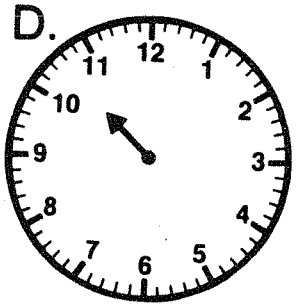

D.

10:30

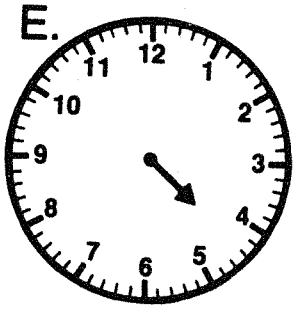

E.

4:30

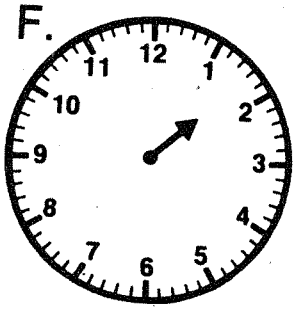

F.

1:30

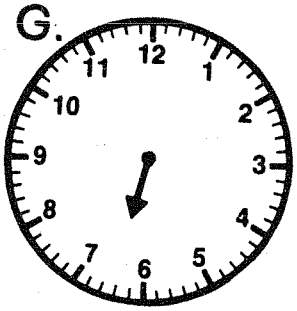

G.

6:30

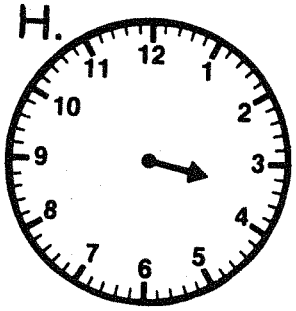

H.

3:30

I.

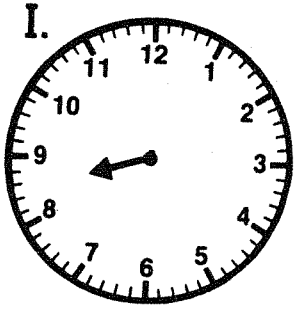

8:30

Brainwork! Fill in the missing word. At half past the hour, the minute hand always points to _____.

© Frank Schaffer Publications, Inc.

Name_____ Date_____

Thirty Family: Write the Time

Directions: Write the digital time under each clock.

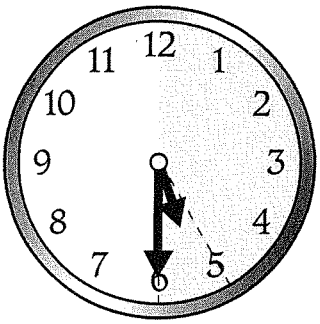

5:30

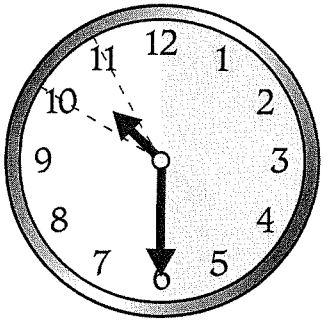

_____:_____

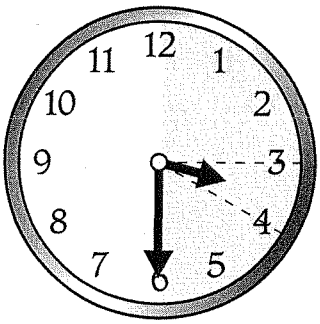

_____:_____

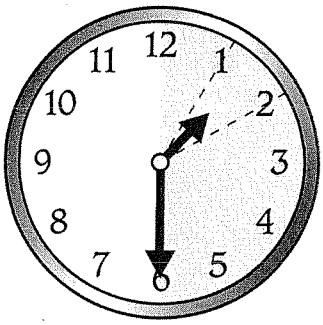

_____:_____

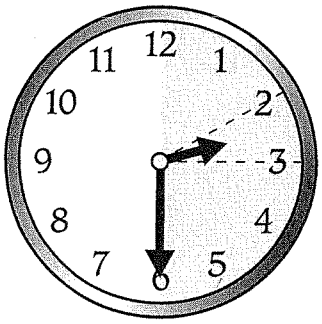

_____:_____

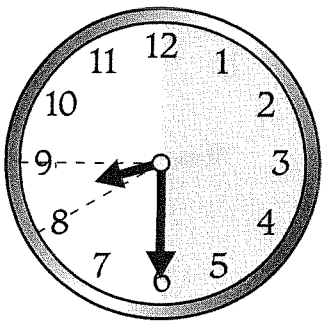

_____:_____

Copyright © 2003 Linworth Publishing, Inc.

Name_____ Date_____

Thirty Family: Write the Time

Directions: Write the digital time under each clock.

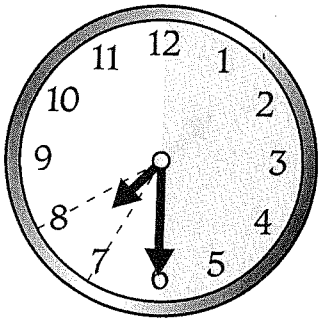

7:30

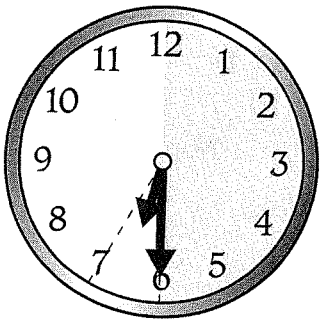

_____:_____

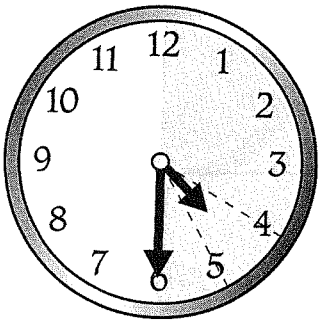

_____:_____

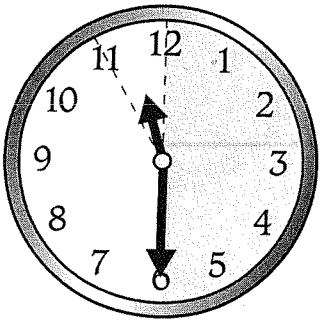

_____:_____

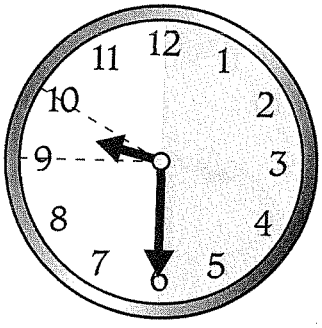

_____:_____

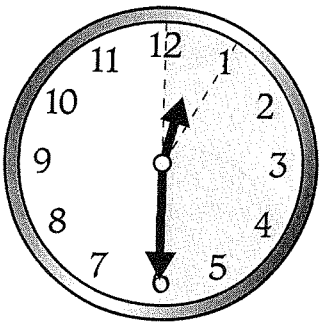

_____:_____

Copyright © 2003 Linworth Publishing, Inc.

Name_____ Date_____

Thirty Family: Draw the Hands

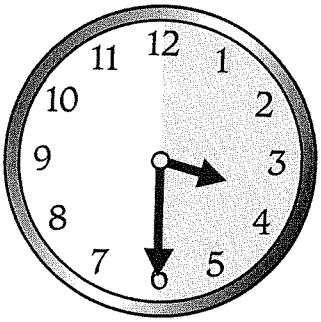

Directions: Draw the hands on each clock to show the time.

3:30

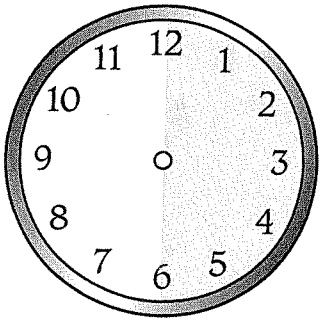

5:30

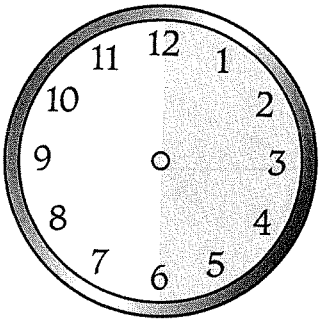

4:30

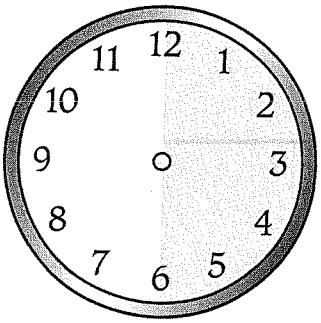

2:30

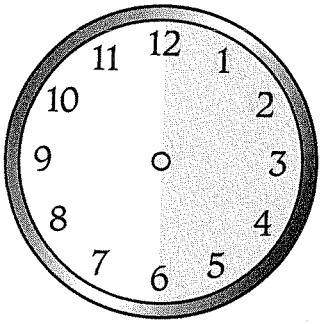

6:30

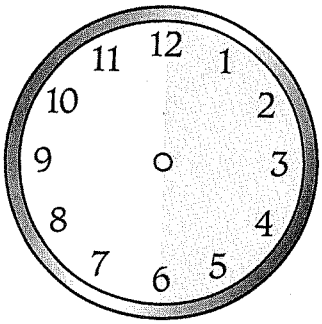

7:30

Copyright © 2003 Linworth Publishing, Inc.